Sri Chaitanya Educational Institutions | Infinity Learn

40 Years of Excellence 1986-2025

SRI CHAITANYA NATION'S 1ST CHOICE FOR IIT-JEE SUCCESS

5 STUDENTS IN TOP 10 IN JEE-ADVANCED 2024 OPEN CATEGORY

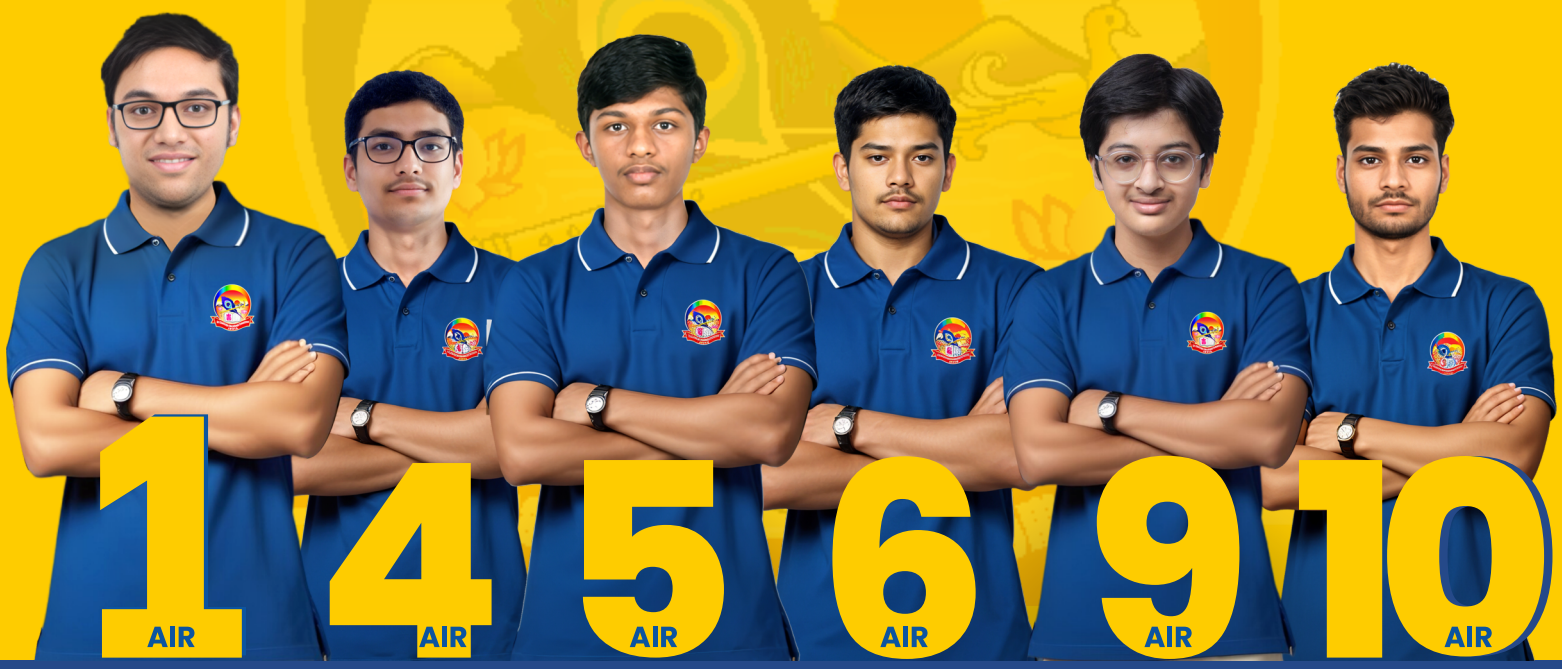

1 AIR	4 AIR	5 AIR	6 AIR	9 AIR	10 AIR
RAGHAV SHARMA Ht. No. 242053073*	RHYTHM KEDIA Ht. No. 247025176*	P KUSHAL KUMAR Ht. No. 246150349	RAJDEEP MISHRA Ht. No. 241016176*	DHRUVIN H DOSHI Ht. No. 241106162	A SIDHVIK SUHAS Ht. No. 246119101

HIGHLIGHTS

BELOW 100 ALL INDIA OPEN CATEGORY RANKS	30
BELOW 500 ALL INDIA OPEN CATEGORY RANKS	122
BELOW 1000 ALL INDIA OPEN CATEGORY RANKS	203
BELOW 100 ALL INDIA CATEGORY RANKS COUNT	146
BELOW 1000 ALL INDIA CATEGORY RANKS COUNT	721
NUMBER OF QUALIFIED RANKS	4187+

Scan QR Code for Admissions

JEE MAIN (JAN) 2025 - SHIFT 2

23-01-2025

JEE Main – 23nd January – 2025 (Shift-2)

[Memory Based Questions]

PHYSICS

1. If angle of prism = angle of min deviation. Given $\mu = \sqrt{3}$, then angle of prism?

   a) 30° b) 60° c) 45° d) 25°

   Ans: (b)

2.

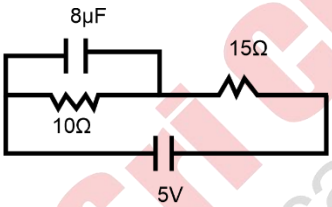

Find charge on capacitor in steady state.

   a) 16μC b) 20μC c) 8μC d) 24μC

   Ans: (a)

3. The value of E_0 is 9.3 V/m and c is 3×10^8 m/s. Find the value of B_0

   a) 1.5×10^{-8} T b) 3.1×10^{-13} T c) 3.5×10^{-7} T d) 3.1×10^{-8} T

   Ans: (d)

4. Two charges +7 mC and -4 mC at (−7,0,0) and (7,0,0). Find electrostatic potential energy. ($\epsilon_0 = 8.85 \times 10^{-12} C^2\ N^{-1}\ m^{-2}$)

   a) 23 kJ b) 14 kJ c) -18 kJ d) 11 kJ

   Ans: (c)

5. Find the wavelength in (nm) of incident radiation where work function is 4.12 eV and stopping potential is 4 V. (hv = 1242eV)

   a) 153 nm b) 128 nm c) 215 nm d) 75 nm

   Ans: (a)

JEE ADVANCED
VAVILALA CHIDVILAS
H.T.No. 236165088
CLASSROOM STUDENT FROM GRADE VI-XII

NEET
B VARUN CHAKRAVARTHI
H.T.No. 1205120175
CLASSROOM STUDENT FROM GRADE VI-XII

JEE MAIN
S VENKAT KOUNDINYA
H.T.No. 230310124339
CLASSROOM STUDENT FROM GRADE I-XII

6. Match the following

(A) Magnetic permeability	(p) $[M^1A^{-1}T^{-2}]$
(B) Torsional constant	(q) $[L^2A^1]$
(C) Magnetic induction	(r) $[M^1L^2\ T^{-2}]$
(D) Magnetic moment	(s) $[M^1L^1A^{-2}T^{-2}]$

a) A-s, B-r, C-p, D-q b) A-q, B-r, C-p, D-s

c) A-s, B-p, C-r, D-q d) A-s, B-s, C-p, D-r

Ans: (a)

7. A satellite is nine times closer to earth compared to moon. Time period of moon is 27 days then period of satellite is

a) 4 days b) 1 day c) 3 days d) 5 days

Ans: (b)

8. In a series LCR circuit, inductance $L = 30$ mH and capacitance $= 300\ \mu$F. The angular frequency of the source when current has maximum amplitude in the circuit is

(a) $\frac{10^4}{2\pi}$ rad/s (b) $\frac{10^5}{2\pi}$ rad/s (c) 10^5 rad/s (d) $\frac{10^3}{6\pi}$ rad/s

Ans: (d)

9. $E = E_0\sin\left((30 \times 10^{-3})x - (6000)t\right)$, Here the velocity of the wave is

a) 1.3×10^5 m/s b) 1.7×10^8 m/s c) 2×10^5 m/s d) 3×10^{15} m/s

Ans: (c)

10. In a concave mirror of focal length f, when it is immersed in a medium of R. I. μ. Now the focal length becomes?

a) f b) $\frac{f}{\mu}$ c) $\left(\frac{f}{\mu-1}\right)$ d) fu

Ans: (a)

JEE ADVANCED
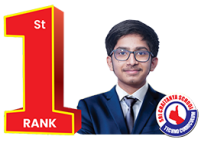
VAVILALA CHIDVILAS
H.T.No. 236165088
CLASSROOM STUDENT FROM GRADE VI-XII

NEET
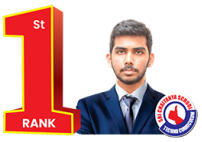
B VARUN CHAKRAVARTHI
H.T.No. 1205120175
CLASSROOM STUDENT FROM GRADE VI-XII

JEE MAIN
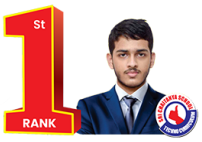
S VENKAT KOUNDINYA
H.T.No. 230310124339
CLASSROOM STUDENT FROM GRADE I-XII

11.

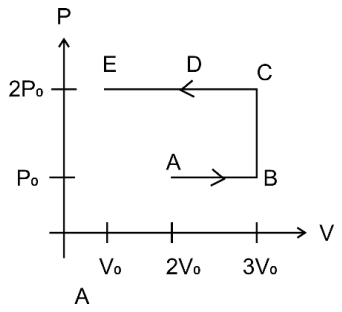

Find the work done in the cycle ABCDE

a) $4P_0V_0$ b) $-4P_0V_0$ c) $-3P_0V_0$ d) $3P_0V_0$

Ans: (c)

12. There is a horizontal pipe of variable cross-section having fluid of density ρ flowing through it. At cross section $A\&B$ the velocities are $V_A\&V_B$ and pressure P_A & P_B. Find the correct relation between velocities.

a) $V_A - V_B = \frac{\rho}{2(P_B^2 - P_A^2)}$ b) $V_A - V_B = \frac{2(P_A - P_B)}{\rho}$

c) $V_A^2 - V_B^2 = \frac{2(P_B - P_A)}{\rho}$ d) $V_A^2 - V_B^2 = \frac{2(P_A - P_B)}{\rho}$

Ans: (c)

13. The energy in a system varies with position and time as $E(x,t) = x^3 e^{-\beta t}$, where $\beta = 0.3\text{sec}^{-1}$. Given that the $P\%$ error in $x = 1.2\%$ and that the % error in $t = 1.6\%$, find the maximum % error in E at $t = 5\text{sec}$.

Ans: 6%

14.

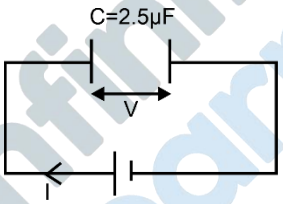

Find the rate of change of voltage $\frac{dv}{dt'}$ given I = 0.25 mA.

Ans: 100V/sec.

15. A particle of mass m is projected at angle 60° with horizontal. If initial kinetic energy is KE_0 and kinetic energy at maximum height is $\frac{KE_0}{x}$, find value of x.

Ans: 4

JEE ADVANCED
VAVILALA CHIDVILAS
H.T.No. 236165088
CLASSROOM STUDENT FROM GRADE VI-XII
NEET
B VARUN CHAKRAVARTHI
H.T.No. 1205120175
CLASSROOM STUDENT FROM GRADE VI-XII
JEE MAIN
S VENKAT KOUNDINYA
H.T.No. 230310124339
CLASSROOM STUDENT FROM GRADE I-XII

CHEMISTRY

1. α-helix, β-sheeted protein structure belongs to which category of structure (is explained by)

   a) Primary b) Secondary c) Tertiary d) Quaternary

   Ans: (b)

2. pH of water is 7 at 25°C, then the pH of water at 180°C will _____

   a) Increases b) Decreases

   c) H^+ increases, OH^- decreases d) Remains constant

   Ans: (b)

3. The atomic number of the element with least melting point in group 14?

   a) 6 b) 14 c) 50 d) 82

   Ans: (c)

4. Which graph represents zero order reaction?

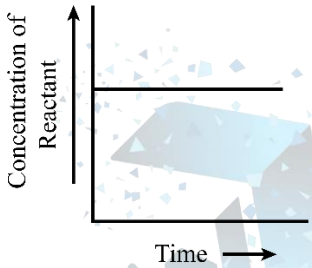

a)

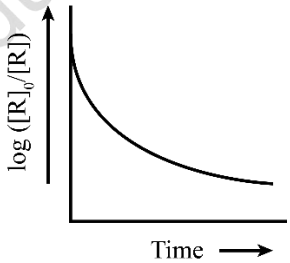

b)

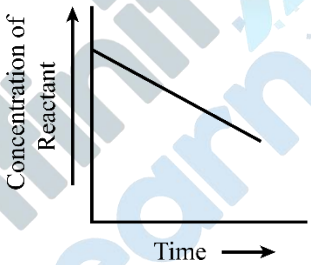

c)

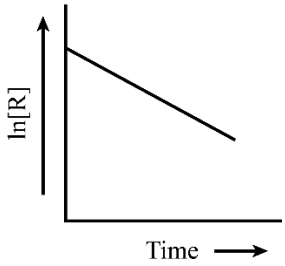

d)

Ans: (c)

JEE ADVANCED
VAVILALA CHIDVILAS
H.T.No. 236165088
CLASSROOM STUDENT FROM GRADE VI-XII

NEET
B VARUN CHAKRAVARTHI
H.T.No. 1205120175
CLASSROOM STUDENT FROM GRADE VI-XII

JEE MAIN
S VENKAT KOUNDINYA
H.T.No. 230310124339
CLASSROOM STUDENT FROM GRADE I-XII

5. 81g of Al reacts with 128g of O_2. Calculate the amount of Al_2O_3 is produced?

a) 164 b) 153 c) 175 d) 181

Ans: (b)

6. Match the following List I with List II.

List-I (Alloys)		**List-II (Metals)**	
A.	Bronze	(i)	Fe, Cr, and Ni
B	Stainless steel	(ii)	Cu and Sn
C	UK Gold Coin	(iii)	Cu and Zn
D	Brass	(iv)	Ag, Cu, Zn and Ni

a) A-(ii), B-(i), C-(iv), D-(iii) b) A-(iii), B-(iv), C-(i), D-(ii)

c) A-(iv), B-(iii), C-(ii), D-(i) d) A-(i), B-(ii), C-(iii), D-(iv)

Ans: (a)

7. By using relation $\Delta G = \Delta H - T\Delta S$, which of the following is incorrect for spontaneous reaction at a given temperature

a) $\Delta H > 0, \Delta S > 0$ b) $\Delta H > 0, \Delta S < 0$ c) $\Delta H < 0, \Delta S > 0$ d) $\Delta H < 0, \Delta S < 0$

Ans: (b)

8. **Statement-I:** For a particular shell, maximum number of orbital is n^2. **Statement-II :** For d-subshell, number of orientation lies between $-l$ to $+l$ including zero.

a) S-I and S-II both are correct

b) S-I and S-II both are incorrect

c) S-I is correct, S-II is incorrect

d) S-I is incorrect, S-II is correct

Ans: (a)

JEE ADVANCED
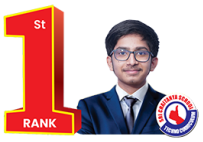
VAVILALA CHIDVILAS
H.T.No. 236165088
CLASSROOM STUDENT FROM GRADE VI-XII

NEET
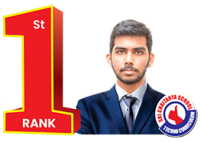
B VARUN CHAKRAVARTHI
H.T.No. 1205120175
CLASSROOM STUDENT FROM GRADE VI-XII

JEE MAIN
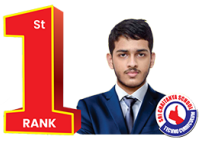
S VENKAT KOUNDINYA
H.T.No. 230310124339
CLASSROOM STUDENT FROM GRADE I-XII

9. 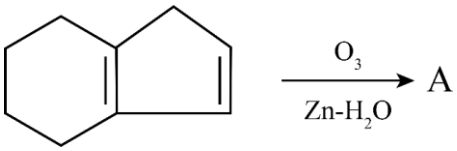

a) 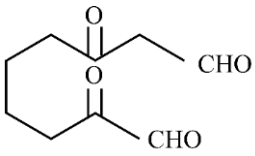

b) 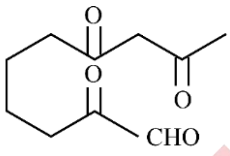

c) 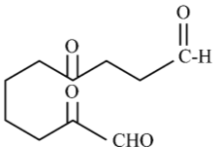

d) 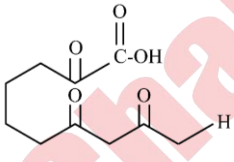

Ans: (a)

10. The total number of isomers possible (aldehyde & ketones) for C_4H_8O are:-

a) 3 b) 4 c) 5 d) 6

Ans: (a)

11. 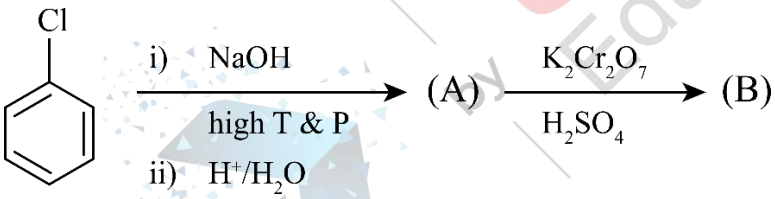

a) 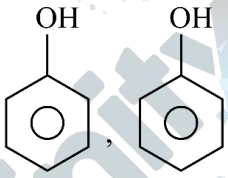

b) 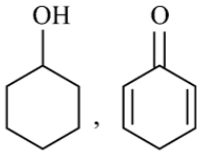

c) 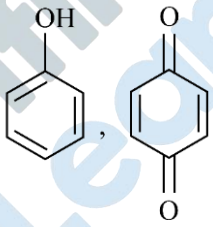

d) None of these

Ans: (c)

JEE ADVANCED
VAVILALA CHIDVILAS
H.T.No. 236165088
CLASSROOM STUDENT FROM GRADE VI-XII
NEET
B VARUN CHAKRAVARTHI
H.T.No. 1205120175
CLASSROOM STUDENT FROM GRADE VI-XII
JEE MAIN
S VENKAT KOUNDINYA
H.T.No. 230310124339
CLASSROOM STUDENT FROM GRADE I-XII

12. Which of the following complex has d^4 configuration?

a) $[Fe(CN)_6]^{3-}$ b) $[MnF_6]^{3-}$ c) $[Co(CN)_6]^{3-}$ d) $[CoCl_4]^{2-}$

Ans: (b)

13.

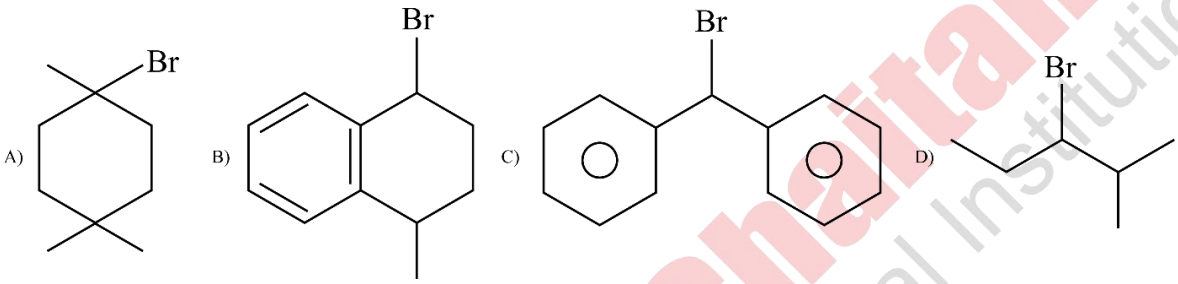

The ascending order of relative rate of solvolysis for following compounds is

a) C > B > A > D b) C > D > A > B

c) A > B > C > D d) B > A > C > D

Ans: (a)

14. Consider the following E° values of given half cell

$E^\circ_{Ag^+/Ag} = 0.8\ V, E^\circ_{Zn^{2+}/Zn} = -0.76\ V$

$E^\circ_{Cu^{2+}/Cu} = 0.34\ V, E^\circ_{Mg^{2+}/Mg} = -2.36\ V$

Then which of the following will have the most negative value of ΔG° ?

a) $Zn|Zn^{2+}||Cu^{2+}|Cu$ b) $Mg|Mg^{2+}||Ag^{2+}|Ag$

c) $Mg|Mg^{2+}||Zn^{2+}|Zn$ d) $Cu|Cu^{2+}||Ag^{2+}|Ag$

Ans: (b)

15. A compound X consume two moles of H_2 and when 'X' heated with $KMnO_4/H^+$gives

$$\begin{matrix} CH_3 \\ CH_3 \end{matrix}\!\!>C=O,\quad CH_3COOH,\quad CH_3-\overset{\overset{O}{||}}{C}-CH_2-CH_2-COOH$$

Number of σ bonds in X are _____.

a) 20 b) 27 c) 18 d) 22

Ans: (b)

JEE ADVANCED
VAVILALA CHIDVILAS
H.T.No. 236165088
CLASSROOM STUDENT FROM GRADE VI-XII
NEET
B VARUN CHAKRAVARTHI
H.T.No. 1205120175
CLASSROOM STUDENT FROM GRADE VI-XII
JEE MAIN
S VENKAT KOUNDINYA
H.T.No. 230310124339
CLASSROOM STUDENT FROM GRADE I-XII

16. When a non-volatile solute (A) is added to a volatile solvent, the vapour pressure of solvent decreases by 10 mm Hg. Mole fraction of solute is 0.2. If second solute (B) is added to the same solution and vapour pressure of solution decreases by 20 mm Hg, calculate mole fraction of second solute in the final solution.

a) 0.3 b) 0.4 c) 0.5 d) 0.6

Ans: (c)

17. $A \xrightarrow{HNO_3} Pb(NO_3)_2 \xrightarrow{H_2SO_4} B \xrightarrow[K_2CrO_4]{\text{Ammonium Acetate Acetic Acid}} C$

Find A, B and C

a) $PbSO_4, PbCrO_4, PbCl_2$ b) $PbCl_2, PbSO_4, PbCrO_4$

c) $PbSO_4, PbCl_2, PbCrO_4$ d) $PbCl_2, PbCrO_4, PbSO_4$

Ans: (b)

18. 0.01 mole of an organic compound (Hydrocarbon) gives 1.76g CO_2 and 0.9g H_2O on complete combustion. Find out chemical formula of compound

a) C_3H_8 b) C_4H_{10} c) C_5H_{12} d) C_6H_{14}

Ans: (b)

19. 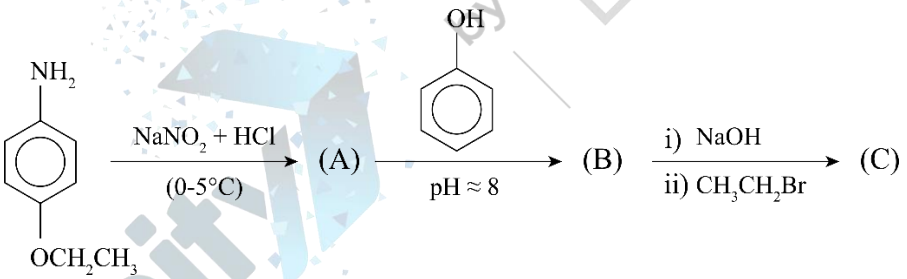

Number of sp^3 hybridised carbon atoms in C is :

Ans: 4

JEE ADVANCED
VAVILALA CHIDVILAS
H.T.No. 236165088
CLASSROOM STUDENT FROM GRADE VI-XII
NEET
B VARUN CHAKRAVARTHI
H.T.No. 1205120175
CLASSROOM STUDENT FROM GRADE VI-XII
JEE MAIN
S VENKAT KOUNDINYA
H.T.No. 230310124339
CLASSROOM STUDENT FROM GRADE I-XII

20. Match the following.

	Reactant		Product
(A)	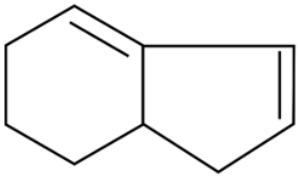	(i)	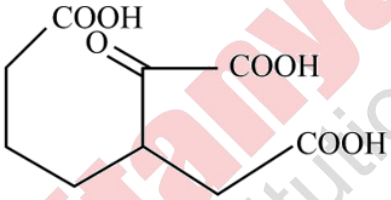
(B)	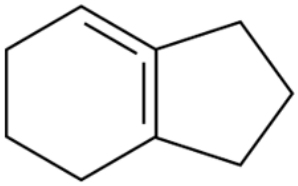	(ii)	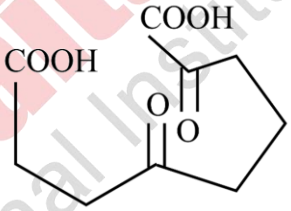
(C)	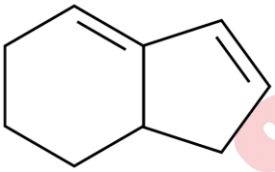	(iii)	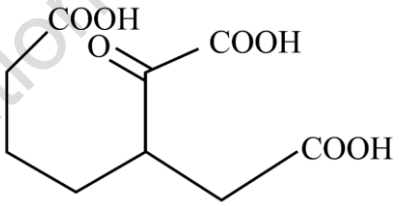
(D)	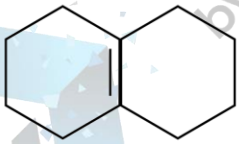	(iv)	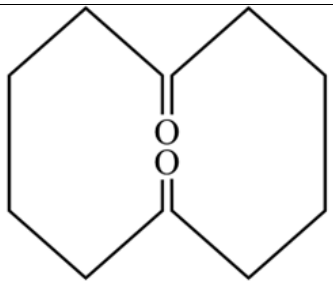

Give correct product of oxidative ozonolysis (O_3/H_2O)

a) A-ii, B-i, C-iii, D-iv

b) A-i, B-ii, C-iii, D-iv

c) A-i, B-ii, C-iv, D-iii

d) A-i, B-iv, C-ii, D-iii

Ans: (b)

JEE ADVANCED
VAVILALA CHIDVILAS
H.T.No. 236165088
CLASSROOM STUDENT FROM GRADE VI-XII

NEET
B VARUN CHAKRAVARTHI
H.T.No. 1205120175
CLASSROOM STUDENT FROM GRADE VI-XII

JEE MAIN
S VENKAT KOUNDINYA
H.T.No. 230310124339
CLASSROOM STUDENT FROM GRADE I-XII

MATHEMATICS

1. If the square of the shortest distance between the lines $\frac{x-2}{1}=\frac{y-1}{2}=\frac{z+3}{-3}$ and $\frac{x+1}{2}=\frac{y+3}{4}=\frac{z+5}{-5}$ is $\frac{m}{n}$, where m,n are coprime numbers then m + n is equal to?

   a) 6 b) 9 c) 14 d) 21

   Ans: (b)

2. $A=(a_{ij})$ Given $A\begin{bmatrix}0\\1\\0\end{bmatrix}=\begin{bmatrix}0\\0\\1\end{bmatrix}, A\begin{bmatrix}4\\1\\3\end{bmatrix}=\begin{bmatrix}0\\1\\0\end{bmatrix}, A\begin{bmatrix}2\\1\\2\end{bmatrix}=\begin{bmatrix}1\\0\\0\end{bmatrix}$ Find (a_{23})

   a) -1 b) -3 c) -5 d) -7

   Ans: (a)

3. The system of equations $x+y+z=6, x+2y+5z=9, x+5y+\lambda z=\mu$ has no solution, find λ

   a) 15 b) 17 c) 11 d) 13

   Ans: (b)

4. Let $\int x^3 \sin x dx = g(x)+c$, where c is the constant of integration of

   $8\left(g\left(\frac{\pi}{2}\right)+g'\left(\frac{\pi}{2}\right)\right)=\alpha\pi^3+\beta\pi^2+\gamma, \alpha,\beta,\gamma \in z$, then $\alpha+\beta-\gamma=$

   a) 48 b) 47 c) 55 d) 62

   Ans: (c)

5. α,β are the roots of $x^2-px+q=0$, are 10th, 11th term of $A.P$ of common difference 3/2, Sum of 11 terms = 88 then find, $q-2p=$

   a) 150 b) 123 c) 158 d) 167

   Ans: (c)

6. Consider the terms $8, 21, 34, 47, \ldots .320$. The variance of the given data set is

   a) 8788 b) 8614 c) 720 d) 9402

   Ans: (a)

JEE ADVANCED
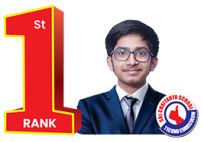
VAVILALA CHIDVILAS
H.T.No. 236165088
CLASSROOM STUDENT FROM GRADE VI-XII

NEET
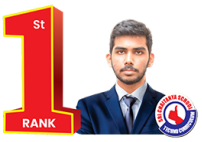
B VARUN CHAKRAVARTHI
H.T.No. 1205120175
CLASSROOM STUDENT FROM GRADE VI-XII

JEE MAIN
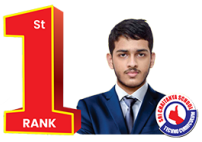
S VENKAT KOUNDINYA
H.T.No. 230310124339
CLASSROOM STUDENT FROM GRADE I-XII

7.

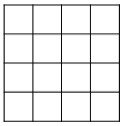

Probability of selecting 2 unit squares randomly from given 4 × 4 grid having no two sides common is

a) 3/2 b) 4/5 c) 1/3 d) 1/5

Ans: (b)

8. The distance of the line $\frac{x-2}{2}=\frac{y-6}{3}=\frac{z-3}{4}$ from the point (1,4,0) along the line $\frac{x}{1}=\frac{y-2}{2}=\frac{z+3}{3}$ is

a) $\sqrt{14}$ b) $\sqrt{17}$ c) $\sqrt{13}$ d) $\sqrt{15}$

Ans: (a)

9. If in the expansion of $(1+x)^p(1-x)^q$ the co-efficients of x and x^2 are 1 and -2 respectively then p^2+q^2 is equal to

a) 13 b) 8 c) 18 d) 20

Ans: (a)

10. The length of the chord of the ellipse $\frac{x^2}{4}+\frac{y^2}{2}=1$, what mid point is $\left(1,\frac{1}{2}\right)$ is

a) $\sqrt{15}$ b) $\frac{1}{3}\sqrt{5}$ c) $\frac{2}{3}\sqrt{15}$ d) $\frac{5}{3}\sqrt{15}$

Ans: (c)

11. $I=\int_0^{\frac{\pi}{2}}\frac{\sin^{\frac{3}{2}}x}{\sin^{\frac{3}{2}}x+\cos^{3/2}x}dx$ then $I=\int_0^{\frac{\pi}{2}}\frac{x\sin x\cos x}{\sin^4 x+\cos^4 x}dx$ equals

a) $\frac{\pi^2}{3}$ b) $\frac{\pi^2}{5}$ c) $\frac{\pi^2}{9}$ d) $\frac{\pi^2}{16}$

Ans: (d)

12. When 5 boys and 4 girls to be arranged in a row then the number of ways arranging no two boys together or all boys sit together

a) 18000 b) 17280 c) 2000 d) 12000

Ans: (b)

JEE ADVANCED
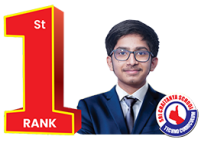
VAVILALA CHIDVILAS
H.T.No. 236165088
CLASSROOM STUDENT FROM GRADE VI-XII

NEET
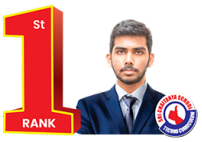
B VARUN CHAKRAVARTHI
H.T.No. 1205120175
CLASSROOM STUDENT FROM GRADE VI-XII

JEE MAIN
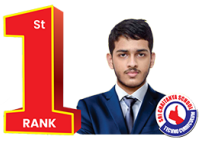
S VENKAT KOUNDINYA
H.T.No. 230310124339
CLASSROOM STUDENT FROM GRADE I-XII

13. $\lim_{x\to\infty} \frac{(2x^2-3x+5)(3x-1)^{\frac{x}{2}}}{(3x^2+5x+4)\sqrt{(3x+2)^x}}$ is equal to

a) $\frac{2}{\sqrt{3e}}$ b) $\frac{2e}{\sqrt{3}}$ c) $\frac{2}{3\sqrt{e}}$ d) $\frac{ze}{3}$

Ans: (c)

14. Let $f(x) = 6 + 16\cos\left(\frac{\pi}{3} - x\right)\cos\left(\frac{\pi}{3} + x\right)\cos x \sin 3x \cos 6x$ if range of $f(x)$ is $[\alpha, \beta]$ then distance of (α, β) from $3x + 4y + 12 = 0$ is

a) 11 b) 12 c) 13 d) 14

Ans: (a)

15.

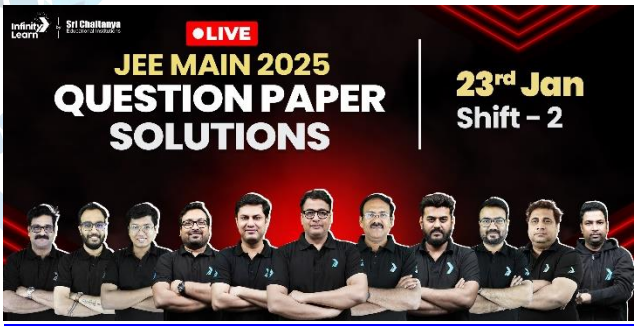

Let S be the region consisting of points (x, y) such that $-1 \le x \le 1$ and $0 \le y \le a + e^{|x|} - e^{-|x|}$ if area bounded by region is $2\left(\frac{e^2+8e+1}{e}\right)$ find 'a'.

a) 9 b) 10 c) 11 d) 9/5

Ans: (b)

Telegram: Contact @InfinityLearnJEE

*****

JEE ADVANCED
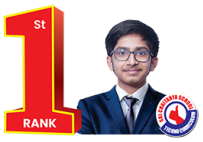
VAVILALA CHIDVILAS
H.T.No. 236165088
CLASSROOM STUDENT FROM GRADE VI-XII

NEET
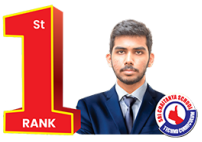
B VARUN CHAKRAVARTHI
H.T.No. 1205120175
CLASSROOM STUDENT FROM GRADE VI-XII

JEE MAIN
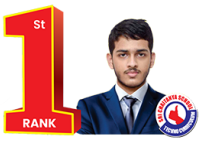
S VENKAT KOUNDINYA
H.T.No. 230310124339
CLASSROOM STUDENT FROM GRADE I-XII

Sri Chaitanya Educational Institutions | Infinity Learn

40 Years of Excellence 1986-2025

JEE MAIN 2024

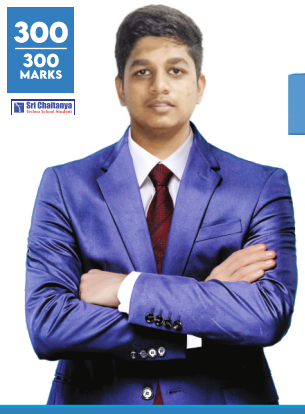

300 / 300 MARKS

1 ALL INDIA RANK

K C BASAVA REDDY
APPL.No. 240310618179*

EMPOWERING EVERY STUDENT
TO BECOME EXTRAORDINARY

PROUDLY ACHIEVED 222 RANKS IN TOP 1000

SEIZES 4 RANKS IN TOP 10 IN ALL-INDIA RANKS

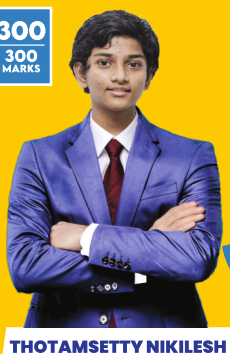

300 / 300 MARKS

ALL INDIA RANK **3** RANK

THOTAMSETTY NIKILESH
APPL.No. 240310813888*

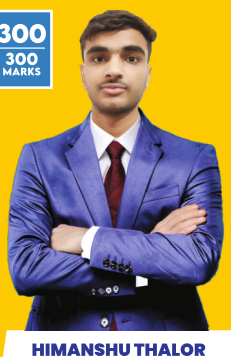

300 / 300 MARKS

ALL INDIA RANK **6** RANK

HIMANSHU THALOR
APPL.No. 240310580429*

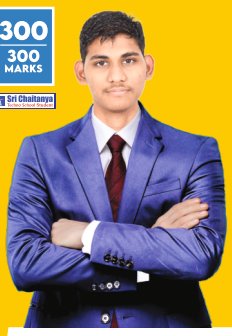

300 / 300 MARKS

ALL INDIA RANK **9** RANK

REDDI ANIL
APPL.No.240310238514

SECURED 25 RANKS IN TOP 100
ALL INDIA OPEN CATEGORY

Sri Chaitanya - Nagpur
DLP Student

Rank	Name	Appl.No.
1	G N NIRMALKUMAR	240310385062**
9	REDDI ANIL	240310238514*
14	K C BASAVA REDDY	240310618179*
20	THOTAMSETTY NIKILESH	240310813888*
21	A V TANISH REDDY	240310807613
22	HIMANSHU THALOR	240310580429**
26	VEDANT SAINI	240310182830
28	P MEET VIKRAMBHAI	240310157524*
34	SANVI JAIN	240310150036*
40	VISHARAD SRIVASTAVA	240310046262*
43	T JAYADEV REDDY	240310167365
46	ISHAAN GUPTA	240310100229*
49	MAVURU JASWITH	240310542275*
52	DORISALA SRINIVASA REDDY	240310682440*
53	ARCHIT RAHUL PATIL	240310512311*
57	KRISHNA AGRAWAL	240310285850*
60	AYUSH GANGAL	240310270709
68	PALAGIRI SATHISH REDDY	240310905497
70	MD K GHOUSE MOHIUDDIN	240310176352
76	T V S SAI NAGA BHUSHAN	240310868568
92	M M PRUTHVI RAJ	240311084545
93	M SAI SIVA LOCHAN	240310866829*
95	RAJDEEP MISHRA	240310265621*
96	MANOJ SOHAN GAJULA	240310529661
98	KRISH NARSARIA	240310028286*

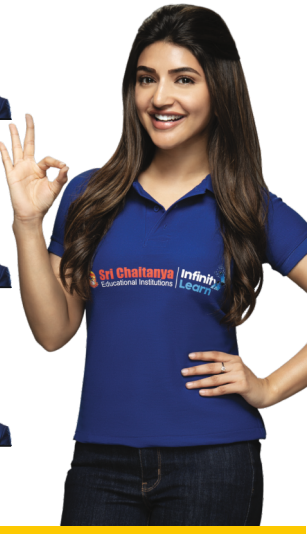

Below 100 All-India Open Category Ranks **25**

Below 500 All-India Open Category Ranks **108**

Below 1000 All-India Open Category Ranks **222**

Below 100 All-India All Category Ranks **97**

Below 1000 All Category Ranks **888**

TOTAL QUALIFIED RANKS FOR JEE ADVANCED-2024 21,987

FOR OFFER ON JEE MAIN & JEE ADVANCED COURSES

SCAN THE QR CODE